Year 2

All of our work for the next two weeks is based around the book 'Starry Eyed Stan!' Please find todays learning tasks below.

The table below explains the tasks and you will find the resources underneath. Your child will know which challenge they usually access in each subject and which task will be appropriate for them.

Year group: 2 Date: 03.07.20			
English	Starry eyed Stan! Please read the story again or retell it to your family. There is a Powerpoint of the story or you can listen or read to the e –book.		
	Bronze	**Silver**	**Gold**
	Today you are going to sequence the story cards and retell it to someone, then talk about what might happen in an alternative version of the story – What would you change? What could be next for Starry eyed Stan?		
Maths	Warm Up – follow this link to complete your maths warm up. https://www.bbc.co.uk/bitesize/topics/zqbg87h This is a game linked to multiplying and dividing.		
	Bronze	**Silver**	**Gold**
	Today there are a variety of multiplication and division challenge cards to complete. Try the ones with one star in the top corner – write the calculation in your book.	Today there are a variety of multiplication and division challenge cards to complete. Try the ones with two stars in the top corner– write the calculation in your book.	Today there are a variety of multiplication and division challenge cards to complete. Try the ones with three stars in the top corner – write the calculation in your book.
Reading **Phonics**	Choose an activity from the reading Bingo sheet. Log in to Spellingshed and play to boost your score and move up your class leader board.		

Unless otherwise specified, please complete the tasks in either your home learning book or print out the document below.

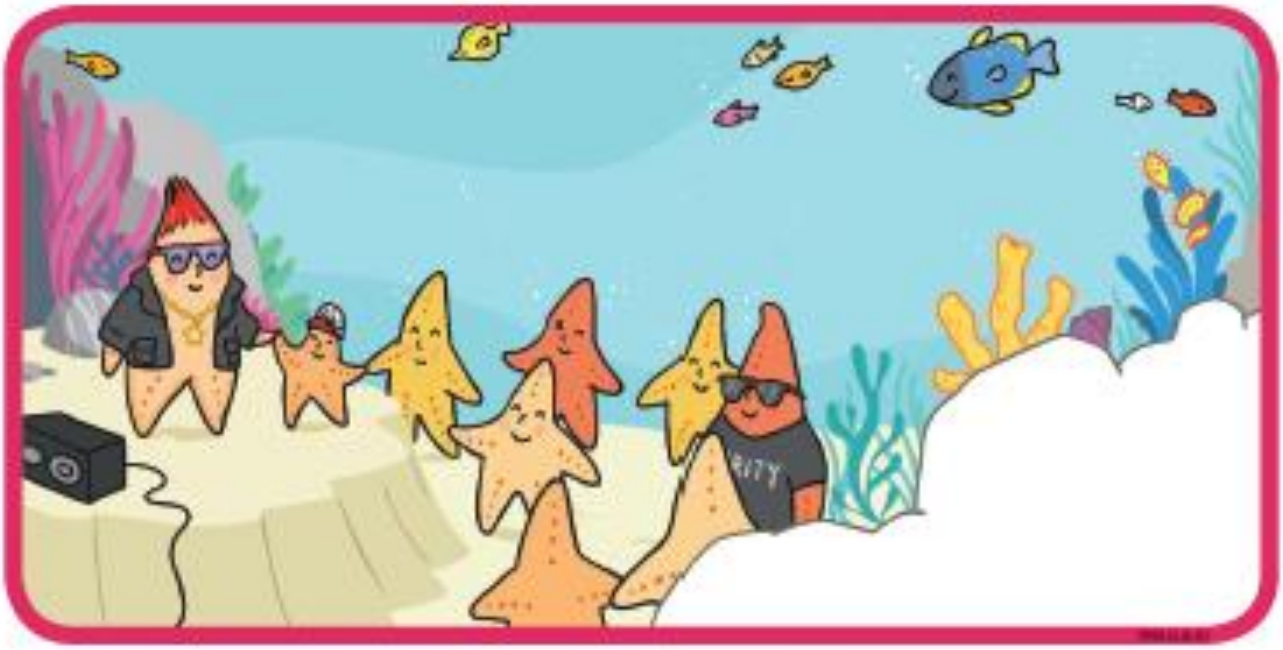

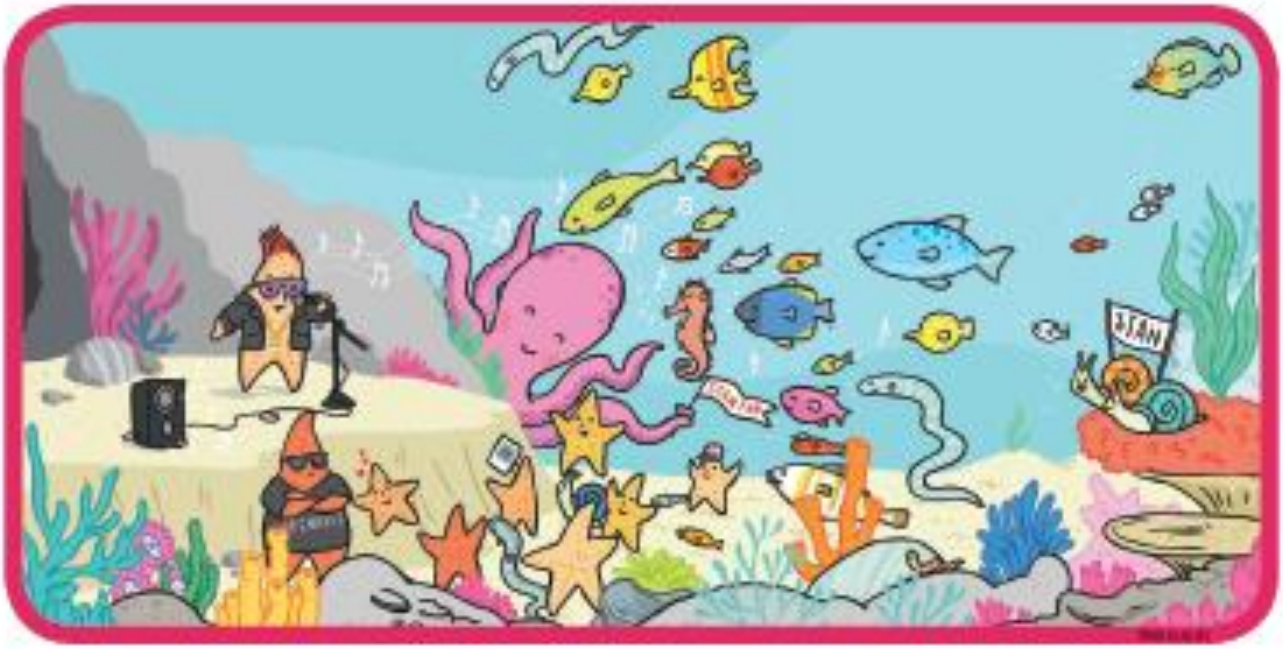

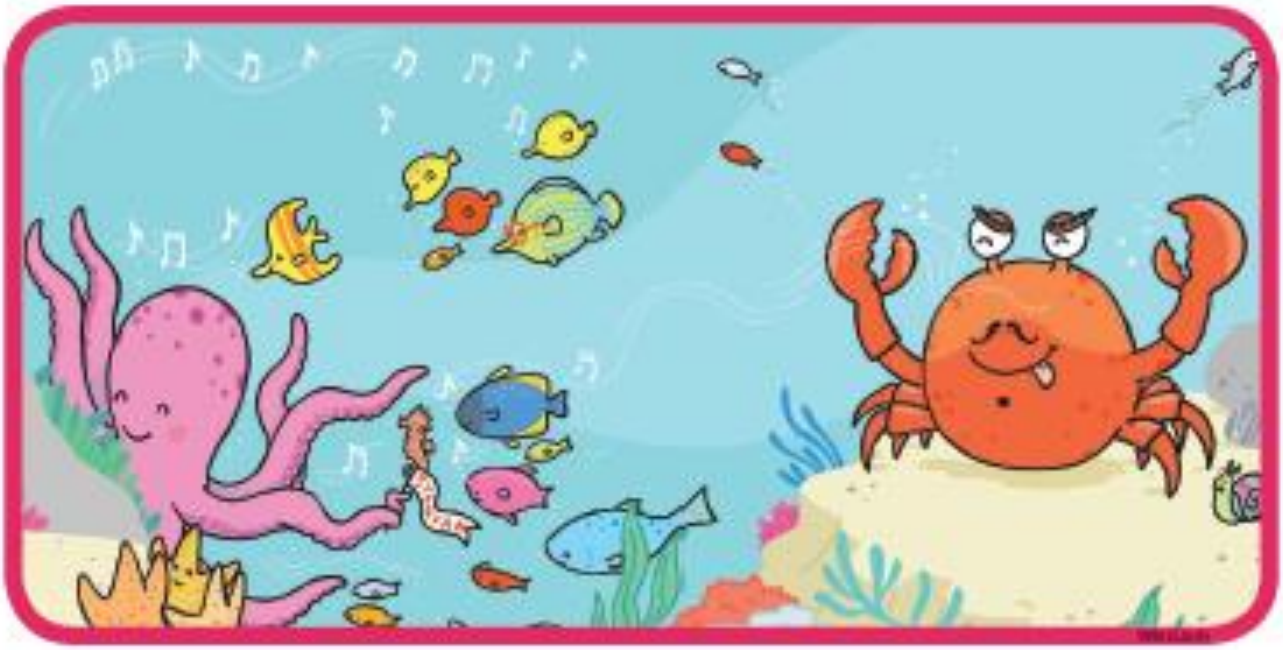

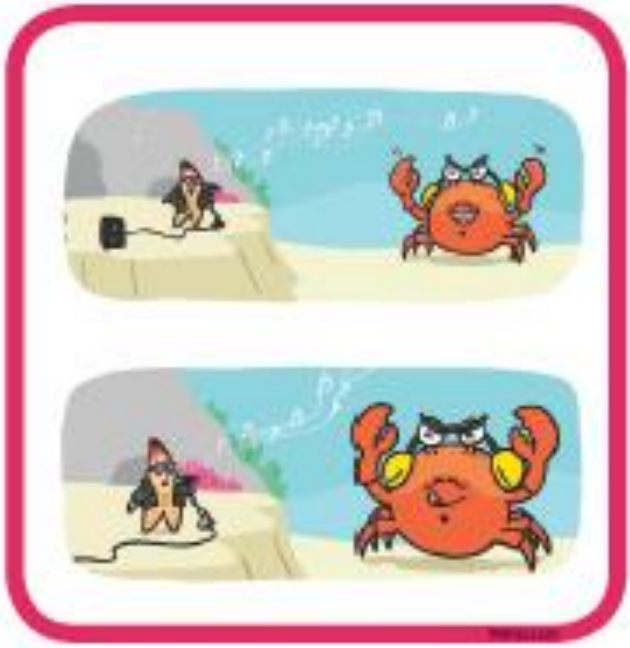

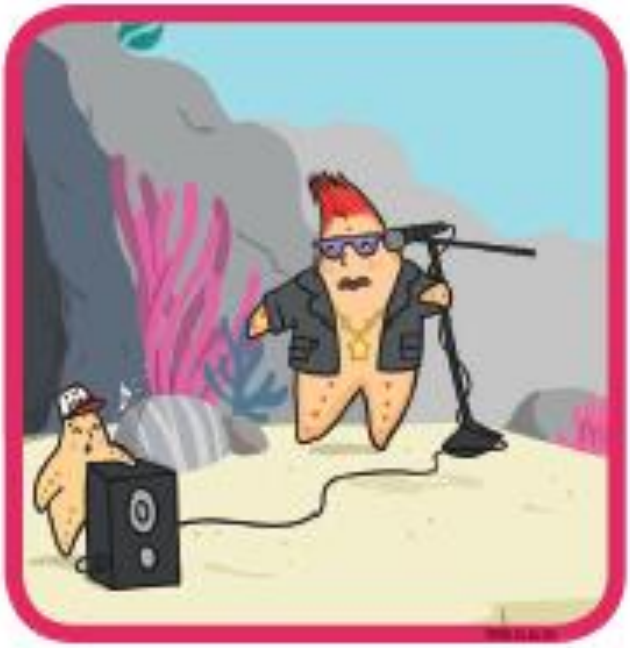

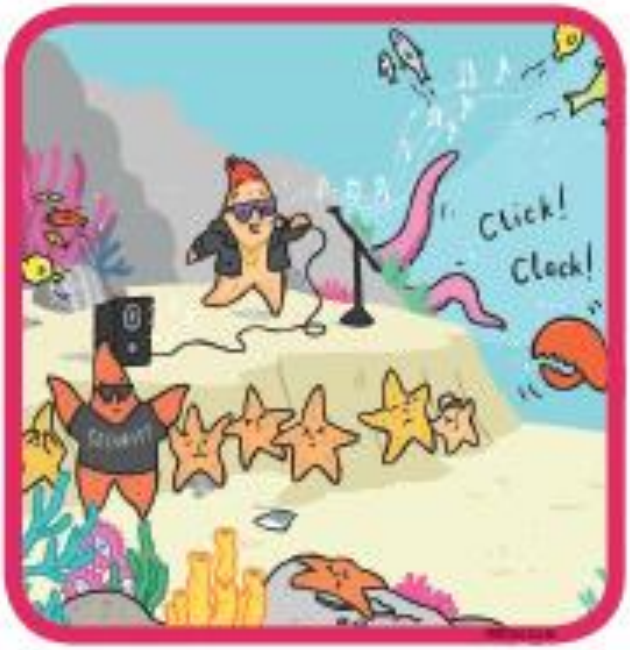
Click!

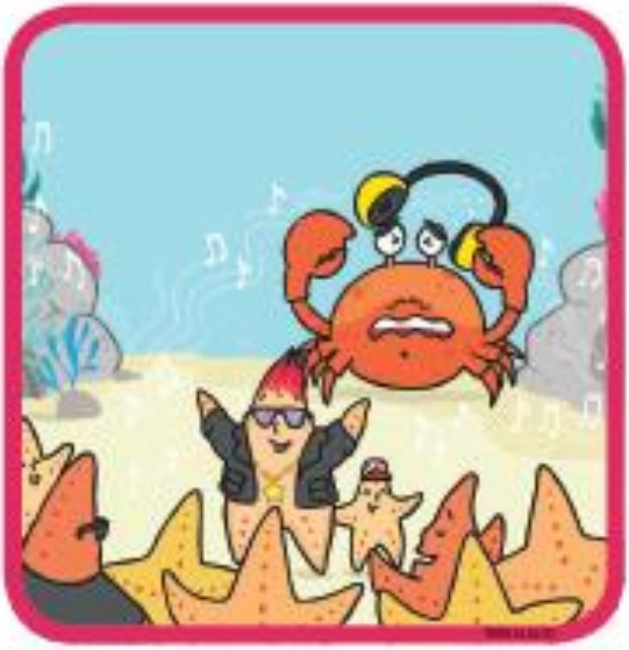

Clock!

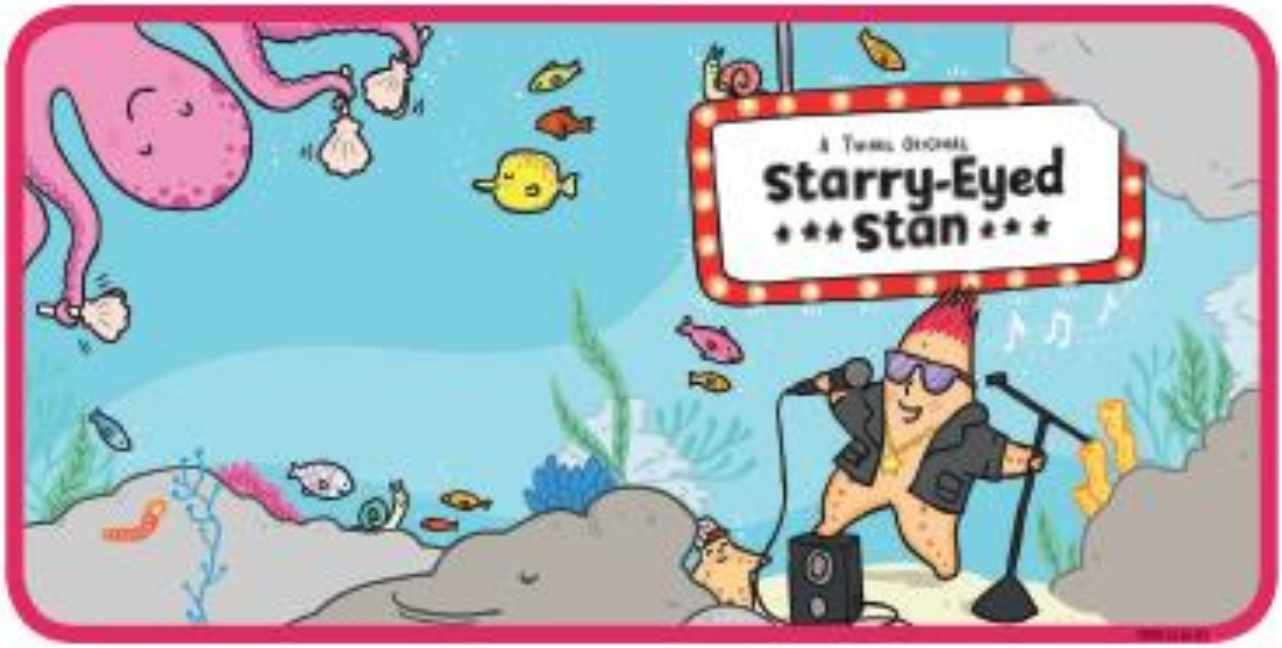
A Twirl Original
Starry-Eyed
Stan

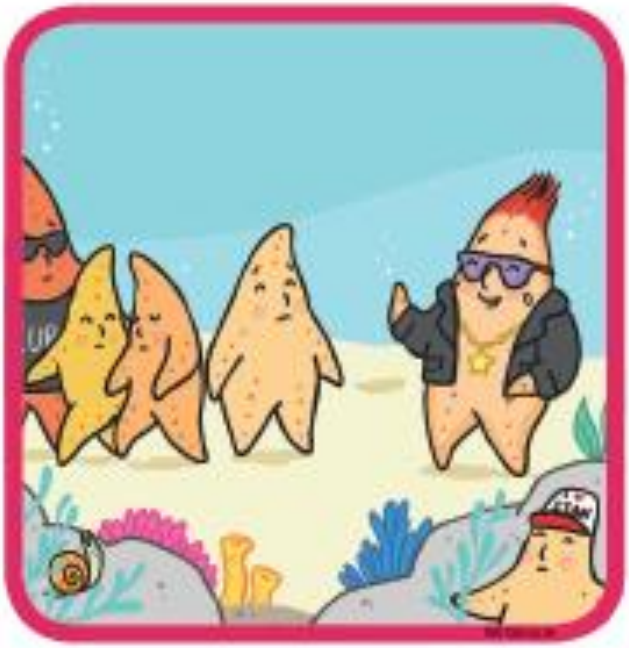

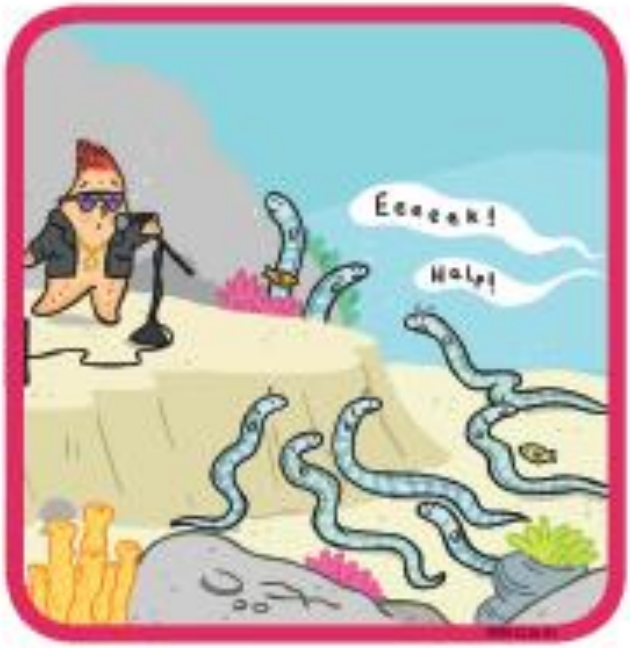
Eeeeek!
Help!

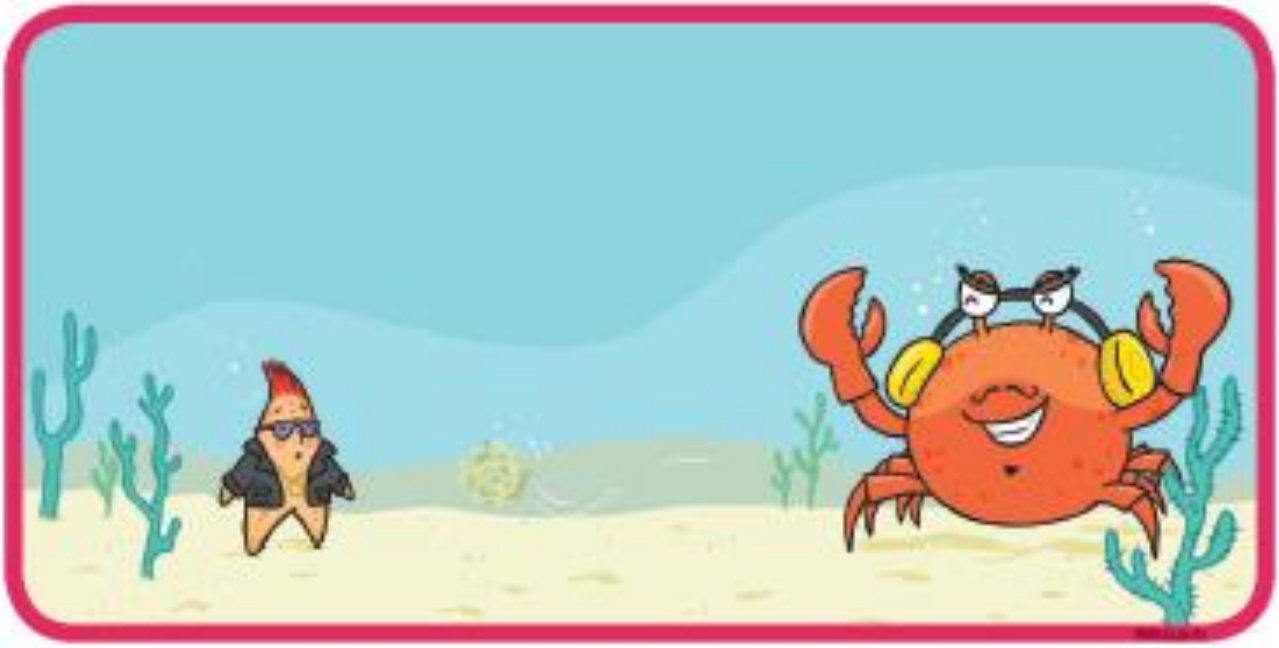

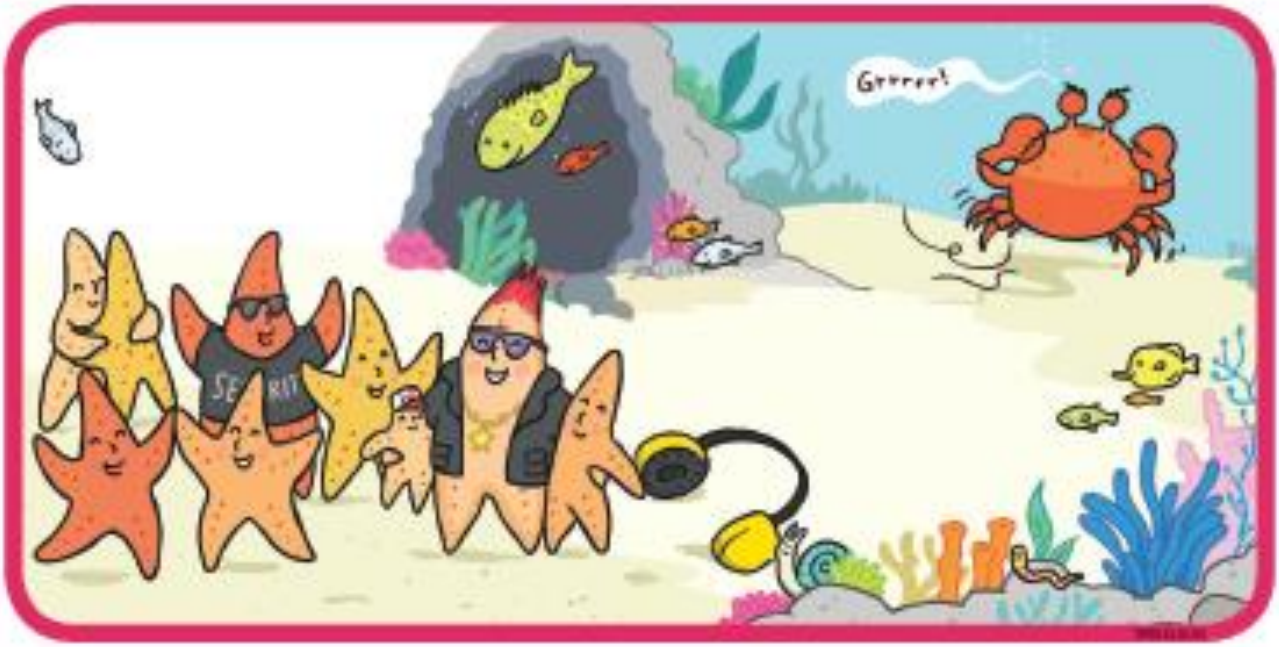
Grrrr!

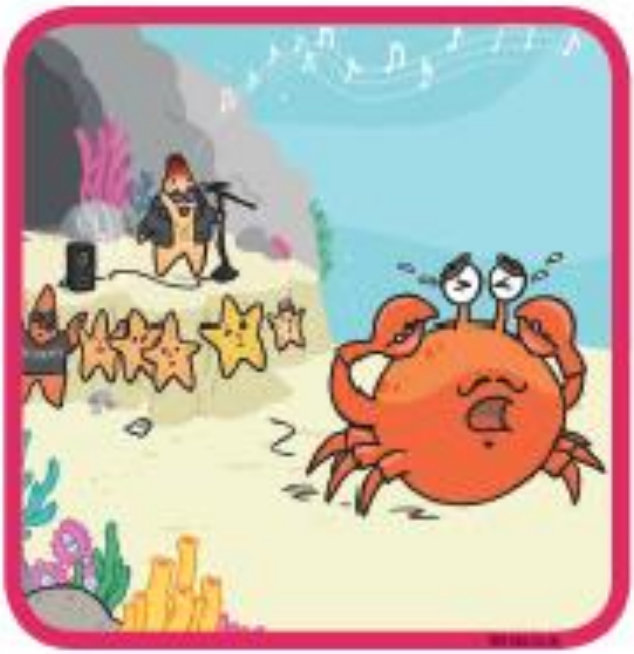

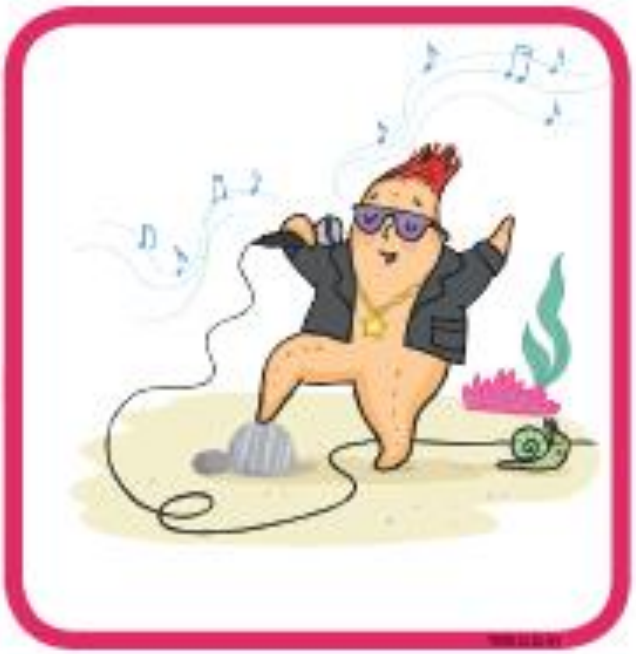

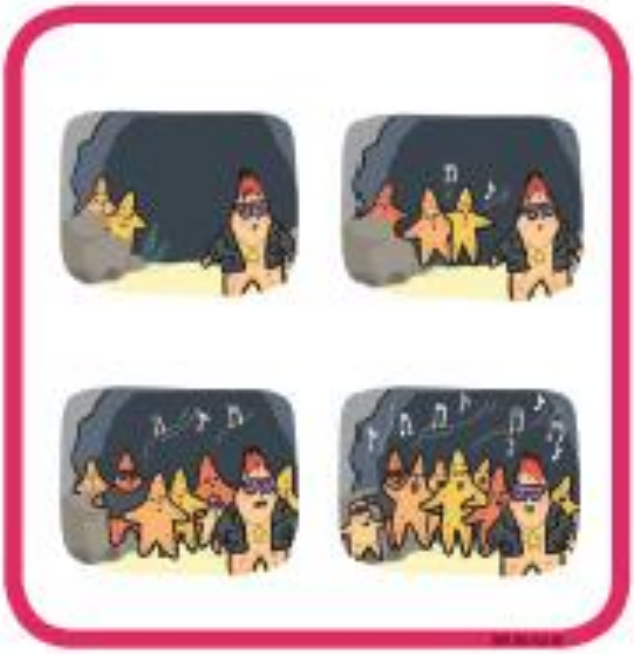

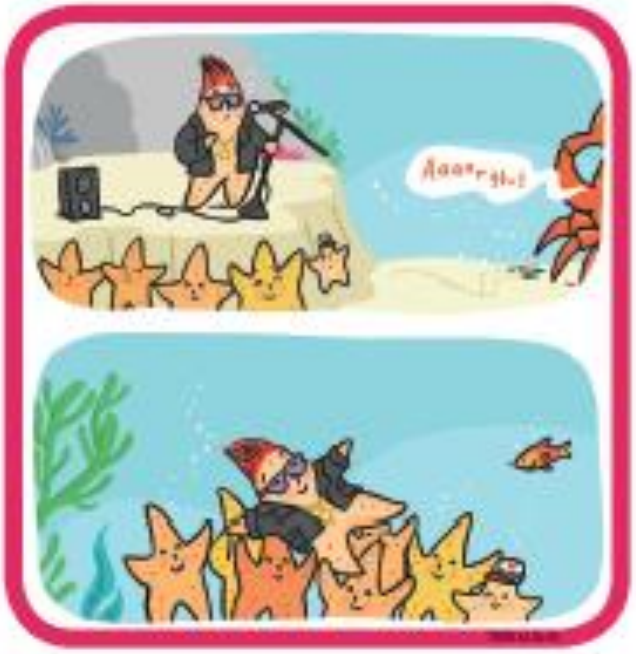
Aaaargh!

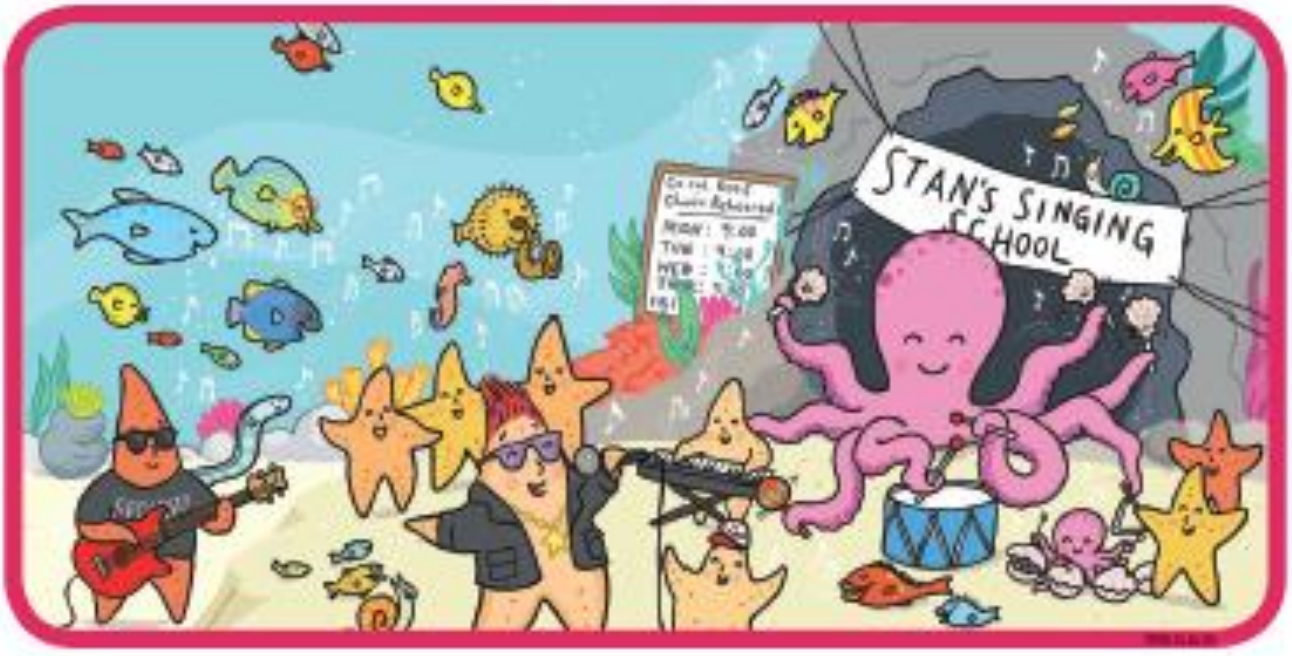
STAN'S SINGING SCHOOL

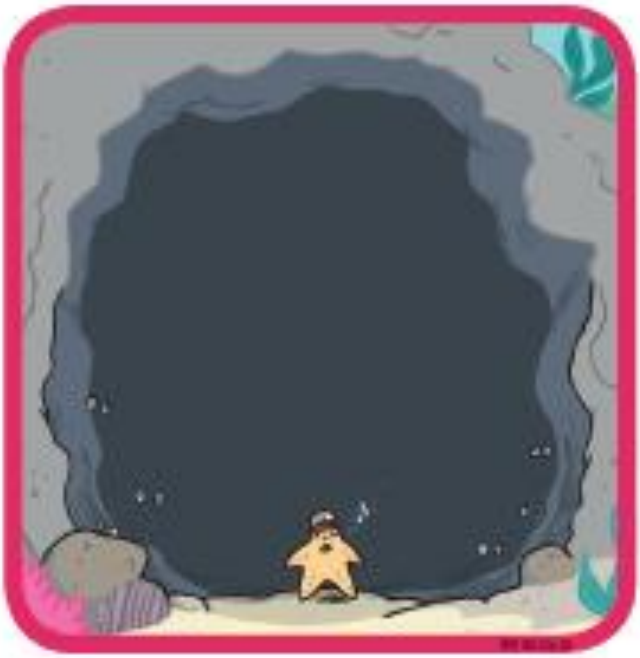

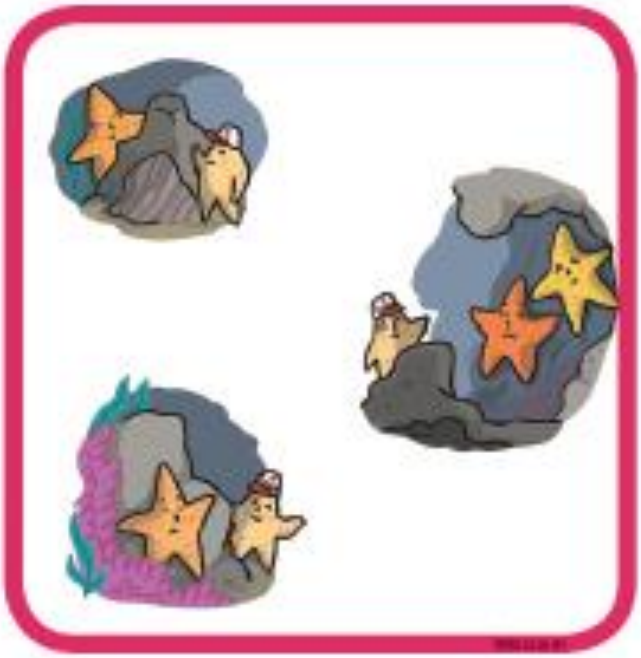

Starry-Eyed Stan

Multiplication and Division Challenge Cards

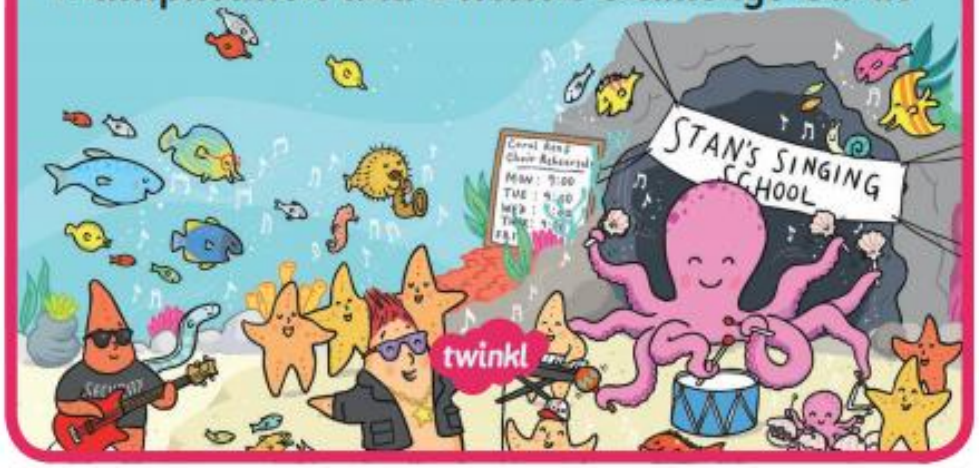

Starry-Eyed Stan Multiplication and Division

1

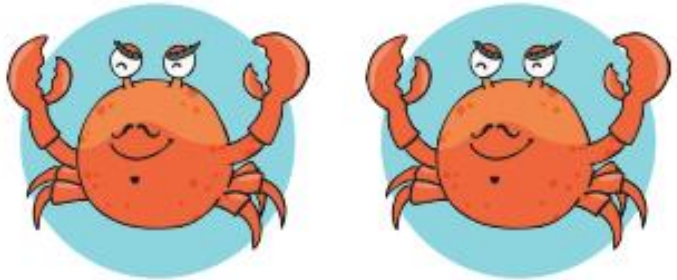

A crab has 2 claws.

How many claws do 2 crabs have altogether?

Starry-Eyed Stan Multiplication and Division

2

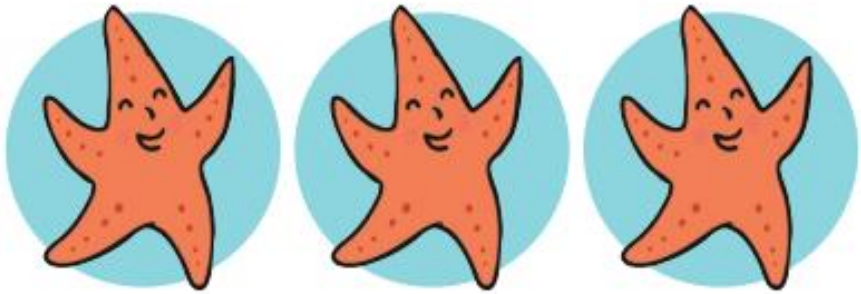

Each starfish has 5 arms.

How many arms do 3 starfish have altogether?

Starry-Eyed Stan Multiplication and Division

3

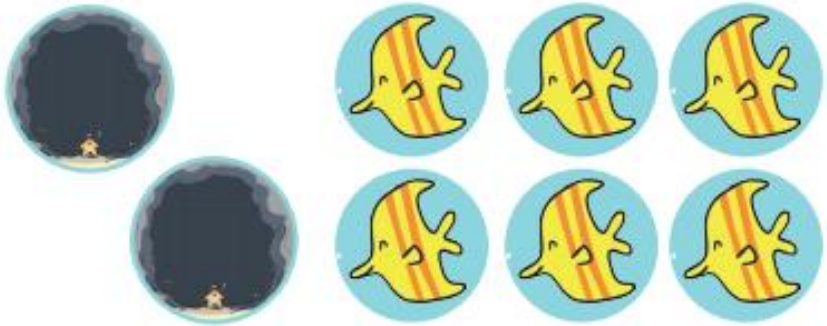

There are 6 fish and 2 caves. There are an equal number of fish in each cave.

How many fish will there be in each cave?

Starry-Eyed Stan Multiplication and Division ★

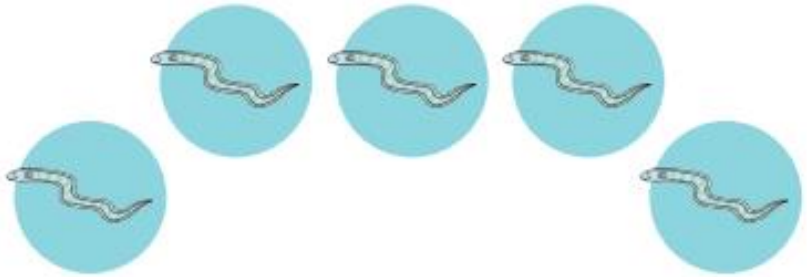

4 There are 5 eels. They catch 10 fish and share them equally.

How many fish do they each get?

Starry-Eyed Stan Multiplication and Division ★★

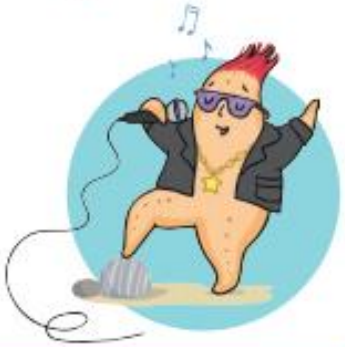

5 Stan sings 5 songs at his concert. Each song lasts for 4 minutes.

How long does his concert last for?

Starry-Eyed Stan Multiplication and Division ★★

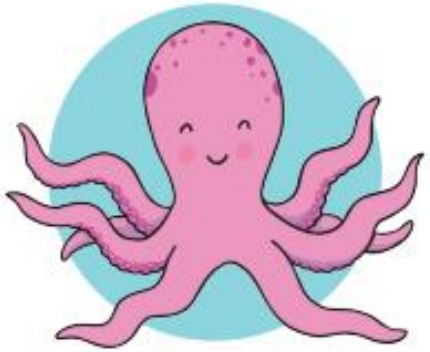

6 An octopus has 8 legs.

How many legs do 2 octopuses have?

Starry-Eyed Stan Multiplication and Division ★★

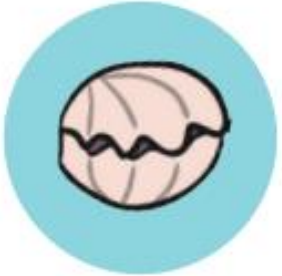

7 There are 14 oysters on the seabed. Half of them start to open.

How many oysters start to open?

Starry-Eyed Stan Multiplication and Division ★★

8

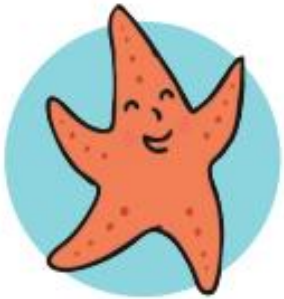

An equal number of starfish sleep on 5 rocks.

If there are 20 starfish, how many sleep on each rock?

Starry-Eyed Stan Multiplication and Division ★★★

9

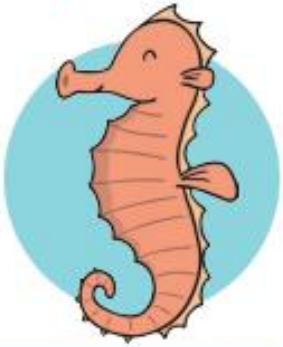

A seahorse lays 10 eggs every day for a whole week.

How many eggs does she lay altogether in one week?

Starry-Eyed Stan Multiplication and Division ★★★

10

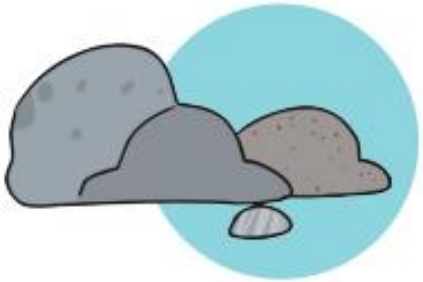

Sea snails like to rest on a rock in pairs. There are 12 rocks.

How many snails could sleep here altogether?

Starry-Eyed Stan Multiplication and Division ★★★

11

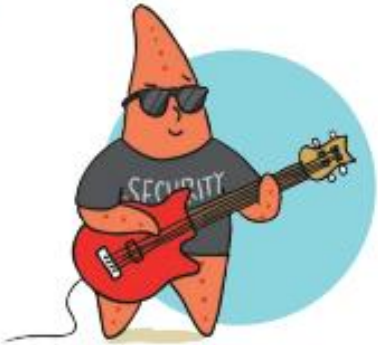

Stan's band need to rehearse for 5 minutes every day.

In total, how many minutes do they rehearse for in a week?

★★★

12

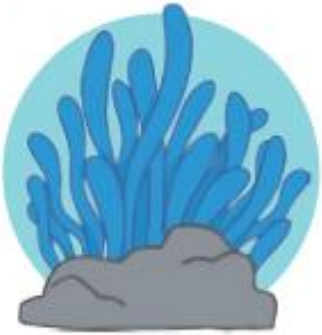

Coral grows 2cm per year. Stan finds a piece that is 22cm tall.

How long has Stan's piece of coral been growing for?

Answers

★

1. 4
2. 15
3. 3
4. 2

★★

5. 20 minutes
6. 16
7. 7
8. 4

★★★

9. 70
10. 24
11. 35 minutes
12. 11 years