Please find todays learning tasks below.

The table below explains the tasks and you will find the resources underneath. Your child will know which challenge they usually access in each subject and which task will be appropriate for them.

Unless otherwise specified , please complete the tasks in either your homework book or on a word document.

Year group: 3 Date: 26th March			
	Bronze	Silver	Gold
English	Speech- Please write what the animals are saying in a sentence. Remember all of your punctuation including inverted commas.	Speech- Re-word and re-write the sentences using the correct punctuation. Please add an adverb to each sentence. Remember capital letters, full stops, commas, exclamation marks, question marks and inverted commas. Don't forget to re-read your sentences.	Speech- Re-write the passage including all of the correct punctuation. Remember- capital letters, full stops, commas, exclamation marks, question marks and inverted commas. Use different verbs instead of said. Don't forget new speaker, new line. I would also like to see a range of adverbs.
Maths	Subtracting amounts of money using the pictorial method. Remember to convert the money into pence before subtracting. Don't forget the largest number must go first.	Subtracting amounts of money using the expanded column method. Remember to convert the money into pence before subtracting. Don't forget the largest number must go first.	Subtraction money word problems using the expanded column method (try the compact method if you feel confident). Don't forget to convert the money into pence before subtracting. Remember the largest number must go first.
Reading	Please follow the link below to access online reading books. Please see the list of books for your child's reading band in their red book. https://www.oxfordowl.co.uk/		
Other	Today's subject focus will be geography- compass directions. Please watch this video which explains the cardinal directions: north, south, east and west. https://www.youtube.com/watch?v=Te0Td0QVoj0 Then complete either the bronze, silver or gold sheet using your knowledge of compass directions.		

English- Bronze

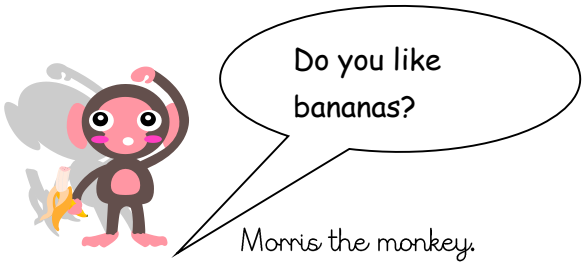

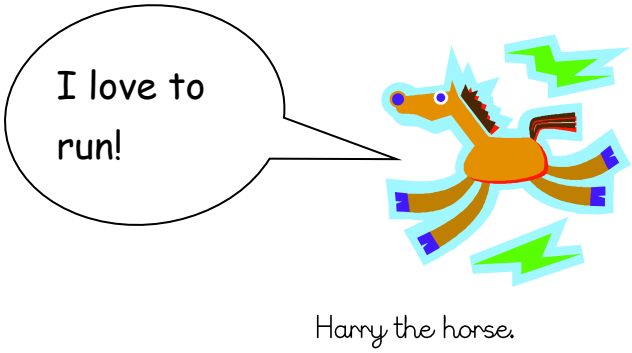

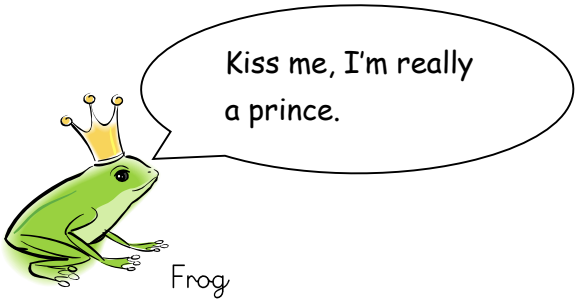

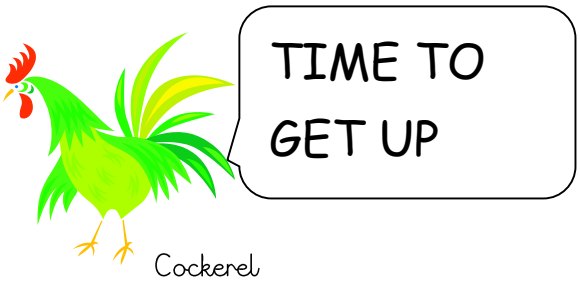

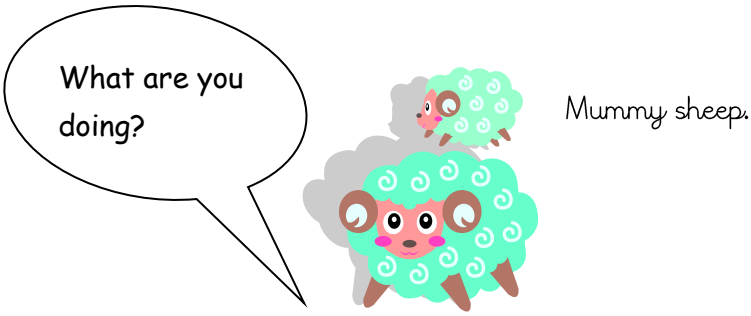

Please re-write what the characters are saying in their speech bubbles into sentences. Remember to use capital letters, full stops, commas, question marks or exclamation marks and inverted commas.

For example: "Do you like bananas?" said Morris the monkey.

English- Silver

Please write these sentences again using the correct punctuation- capital letters, full stops, exclamation marks, questions marks, commas and inverted commas. You will need to re-word the sentences so they make sense.

Add an adverb to each sentence.

For example- "I have toothache," moaned Tim miserably.

Challenge- Can you use different words for 'said'?

1. Tim said he had toothache.
2. The teacher said I may go.
3. Bob said he could not come.
4. Mary asked if she could have another piece of paper.
5. The driver said the bus was already full.
6. Our grandma asked us to go to the farm as soon as possible.
7. I asked her to let me look at the photograph.
8. The tramp asked my mother for an old coat.
9. Father asked me to post this parcel.
10. The guide told us to turn right at the corner.
11. Tim answered this was his seat.
12. Paul asked if he could go with us to the baths.

English- Gold

Please re-write this passage. Remember to include all of the correct punctuation: capital letters, full stops, inverted commas, exclamation marks, questions marks and commas. Make your writing more exciting by using different verbs instead of said.

Don't forget new speaker, new line.

Also add a range of adverbs into your writing.

tim and bob were returning home from school they had been talking about their work when tim suddenly said shall we play marbles
I can't said Bob
why not asked tim
I lost my marbles in a game at lunchtime today answered bob
After a moment's silence tim said perhaps it is just as well because it is too busy on the pavement and it is dangerous to play on the street.

Extension

Write your own conversation including all of the points mentioned above.

Maths- Bronze

1) £5.25 - £4.13 =

2) £4.62 - £2.31 =

3) £7.66 - £2.25 =

4) £3.55 - £2.25 =

5) £4.48 - £2.47 =

6) £6.88 - £3.39 =

Maths- Silver

1) £6.96 - £4.39 =

2) £4.46 - £2.73 =

3) £8.72 - £2.81 =

4) £5.47 - £2.93 =

5) £5.23 - £1.73 =

6) £4.52- £1.56 =

Maths- Gold

1) Alex has £6.53 and spends £2.61 on a packet of cards. How much money does he have left?

2) If a can of coke costs £1.15, how much money does James have left over from his £3.41 pocket money?

3) Billy and Jane compare their money. Billy has £2.75 and Jane has £5.68. How much more does Jane have than Billy?

4) If Steven buys a magazine for £2.67, what is his change from £3.55?

5) Alexander went to the cinema. His ticket cost £3.56 and he paid with a £5 note. How much change does he receive?

6) Magazines cost £4.58, sweets cost £1.89 and a ball costs £2.77. Steph buys a ball with the £4.65 in her pocket. Does she have enough money to buy anything else?

Geography- Compass Directions

Bronze

Compass Directions Bronze

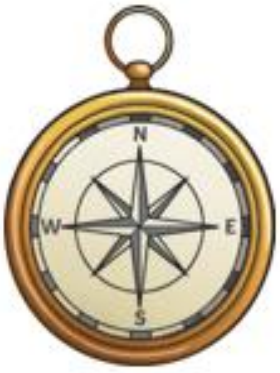

		bakery			mosque	
church		park		hospital		
	taxi rank		postbox			cafe
fire station		toy shop		airport		
	school		vet		pool	
theme park		police station				beach
bus stop		dentist	Start		supermarket	

Compass directions: the town

1. From the start, go north 4 squares. Where are you now?
2. Go east 3 squares. Where are you now?
3. Go south 3 squares. Where are you now?
4. Go west 6 squares. Where are you now?
5. Go east 2 squares. Where are you now?
6. Start at the school. How do you get to the taxi rank?
7. Give directions from the dentist to the toy shop.

Silver

Compass Directions Silver

		bakery			mosque	
church		park		hospital		
	taxi rank		postbox			cafe
fire station		toy shop		airport		
	school		vet		pool	
theme park		police station				beach
bus stop		dentist	Start		supermarket	

Compass directions: the town

1. From the start, go north 4 squares. Where are you now?
2. Go north-east 1 square. Where are you now?
3. Go south 2 squares. Where are you now?
4. Go west 4 squares. Where are you now?
5. Go south-east 2 squares. Where are you now?
6. Start at the school. How do you get to the theme park?
7. Direct someone from the theme park to the hospital.
8. Write directions from somewhere on the map to another place.

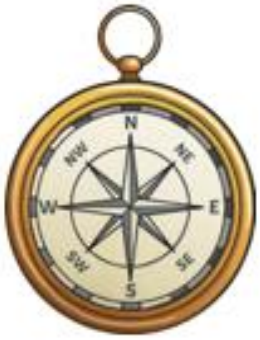

Gold

Compass Directions Gold

		bakery			mosque	
church		park		hospital		
	taxi rank		postbox			cafe
fire station		toy shop		airport		
	school		vet		pool	
theme park		police station				beach
bus stop		dentist	Start		supermarket	

Compass directions: the town

1. From the start, go north 4 squares and 3 squares east. Where are you now?
2. Go south-west 4 squares and west 2 squares. Where are you now?
3. Go north-east 1 square and east 1 square. Where are you now?
4. Go east 4 squares and north-west 1 square. Where are you now?
5. Go north-west 2 squares and north-east 2 squares. Where are you now?
6. Start at the vet. How do you get to the church?
7. Give directions from the park to the pool.
8.

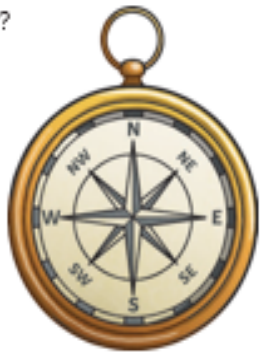

Write directions from somewhere on the map to another place.